# Sparky's Addition Fun!

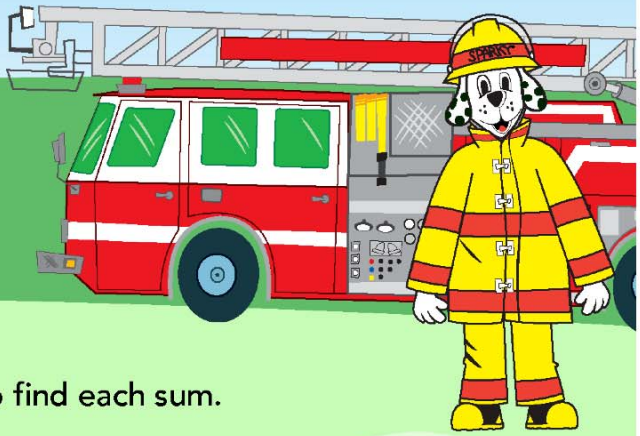

Help Sparky add up all these birthday treats!
How many does he have of each? Finish these equations to find each sum.

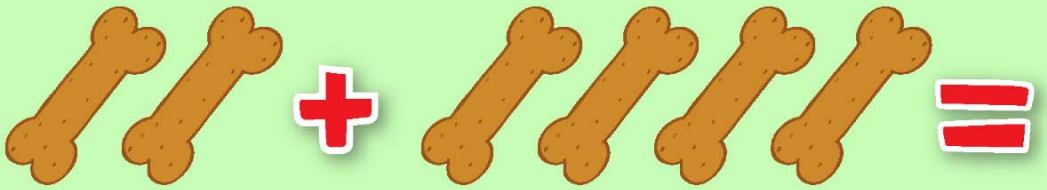

_____ + _____ = _____ dog bones

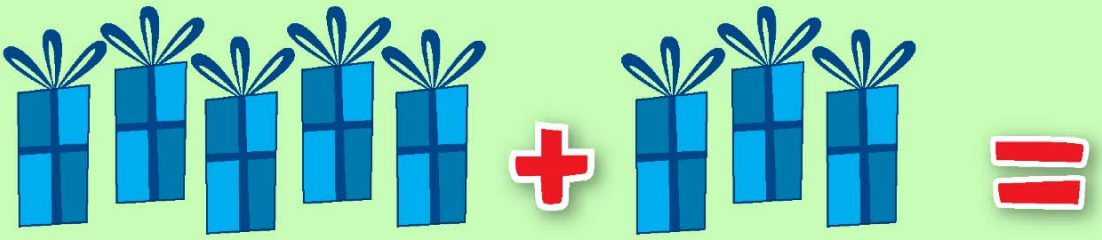

_____ + _____ = _____ presents

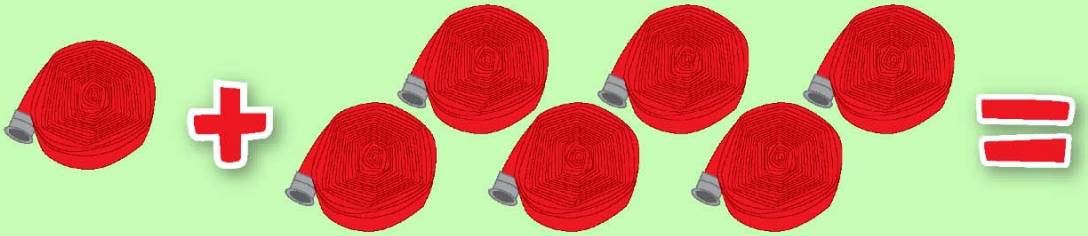

_____ + _____ = _____ fire hoses

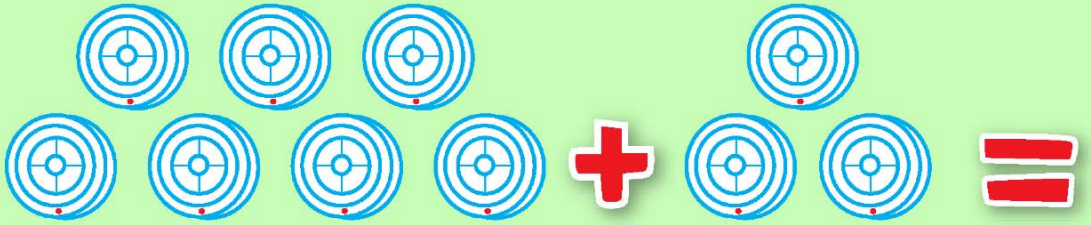

_____ + _____ = _____ smoke alarms

0 1 2 3 4 5 6 7 8 9 10

CCSS.Math.Content.K.OA.A.2 Solve addition and subtraction word problems, and add and subtract within 10, e.g., by using objects or drawings to represent the problem.

CupcakeDigital.com

Sparky the Fire Dog is a registered trademark of NFPA © 2013 Cupcake Digital, Inc